Worksheets PDF
Teaching Resources

Name:_____

Date:_____

ADDITION

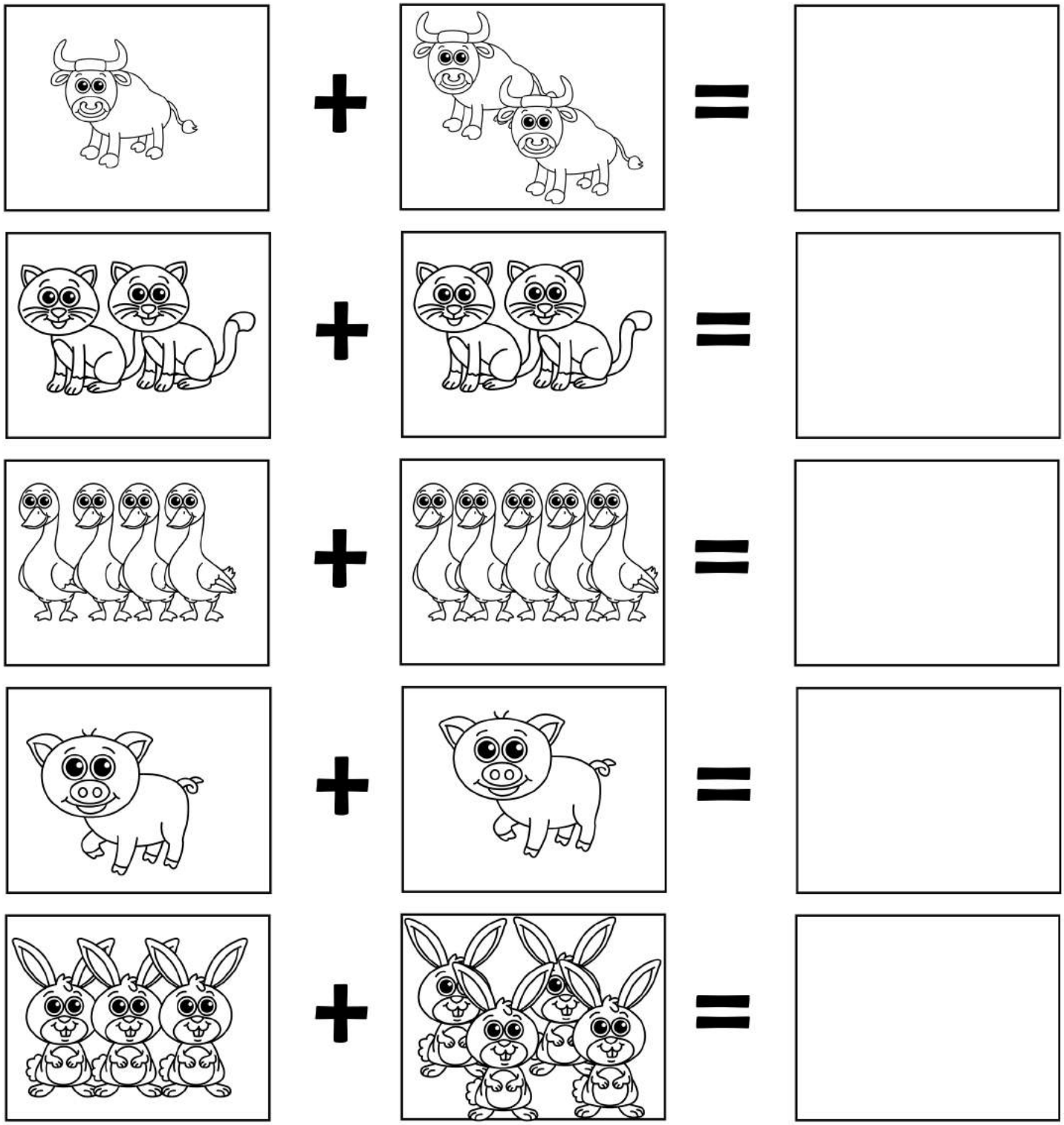

Add the number of images in each box and write the answer in the last box.